Estos niños y niñas han abierto sus huchas.
Cuenta cuántos euros (€) tiene cada uno.

PACO	LOLA	SUSI
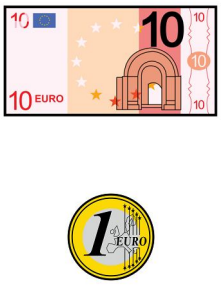	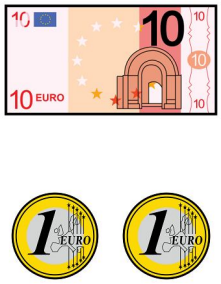	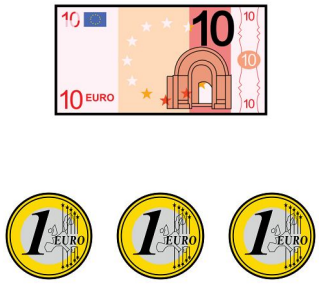
Paco tiene **11** €	tiene.....€	tiene.....€

DANI	PEPE	RITA
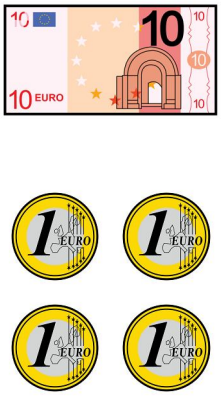	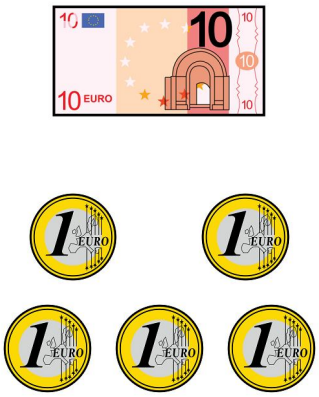	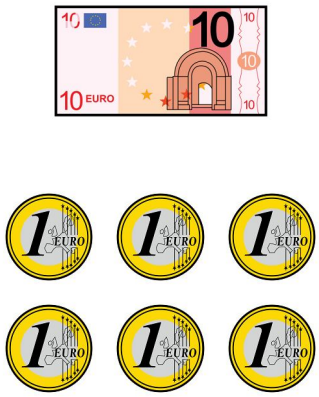
tiene.....€	tiene.....€	tiene.....€

MANU	MILA	JAIME
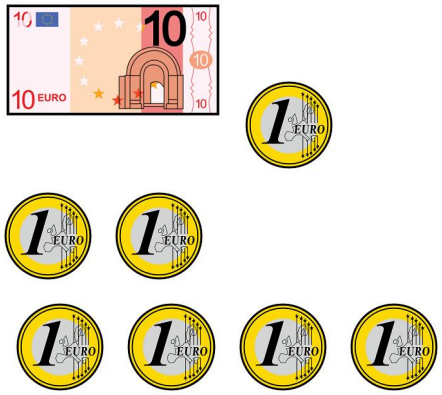	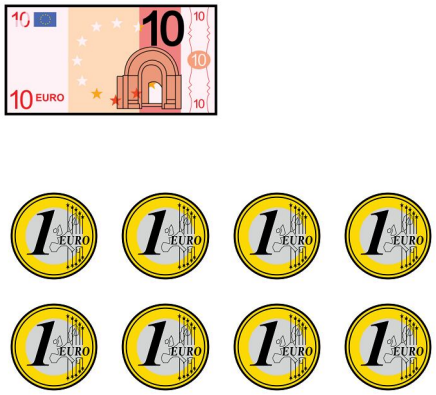	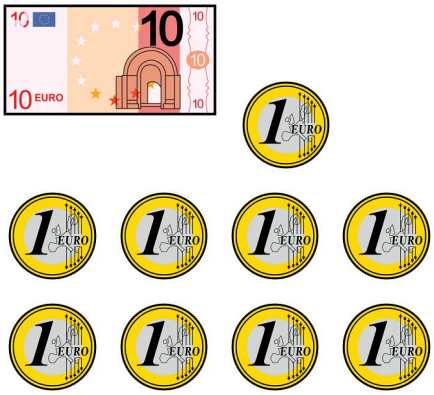
tiene.....€	tiene.....€	tiene.....€

JUAN	CARMEN	JESÚS
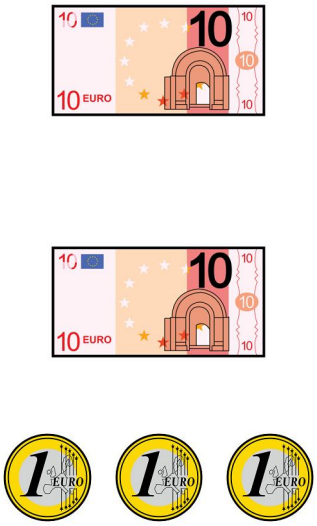	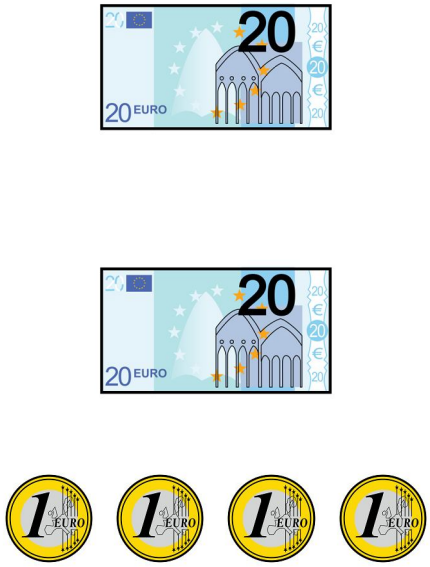	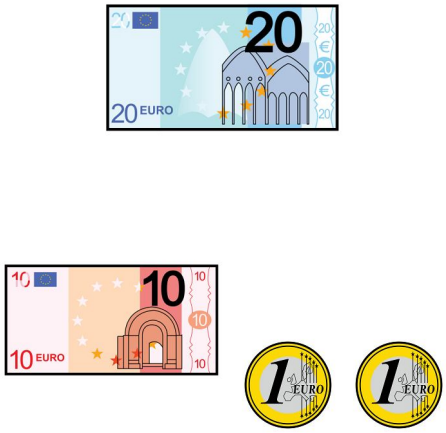
..... tiene.....€	..... tiene.....€	..... tiene.....€

BELÉN	FÁTIMA	GUILLE
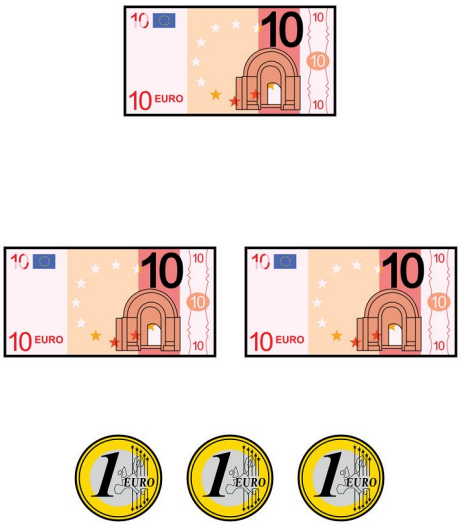	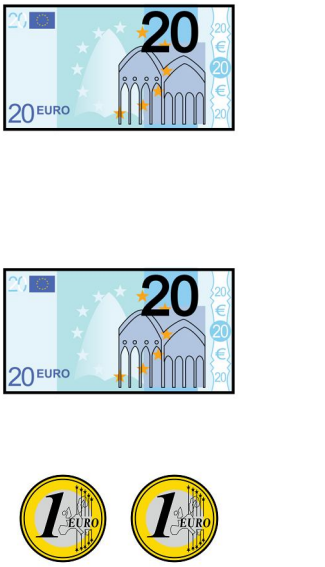	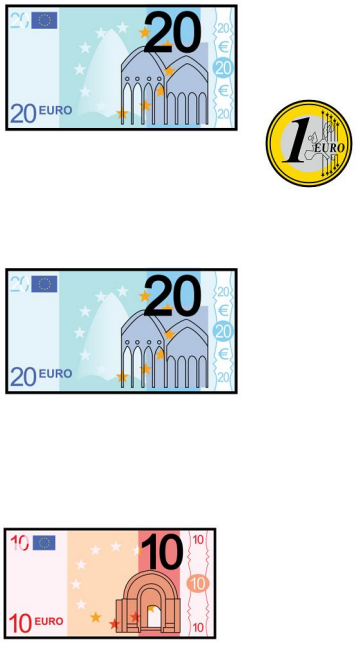
..... tiene .....€	..... tiene .....€	..... tiene. .....€

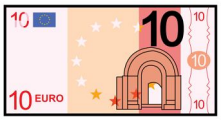 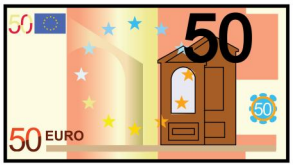 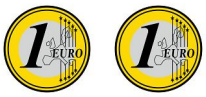	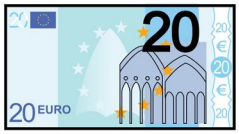 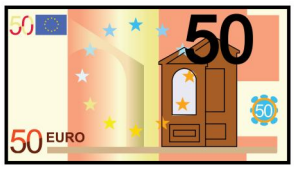 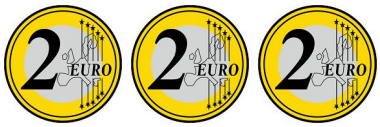	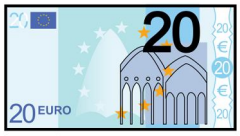 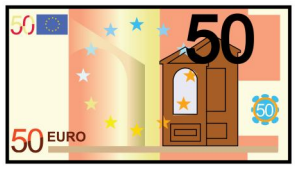
..... tiene.....€	..... tiene.....€	..... tiene.....€

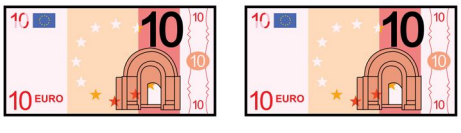 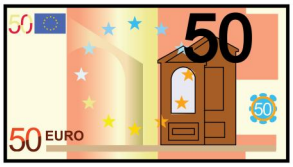 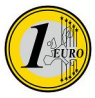 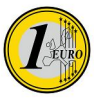	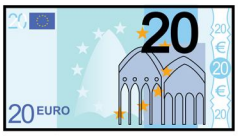 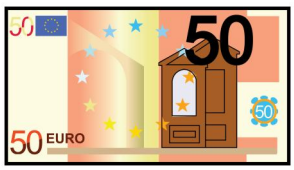 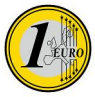	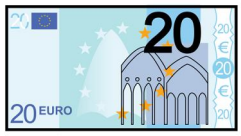 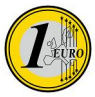 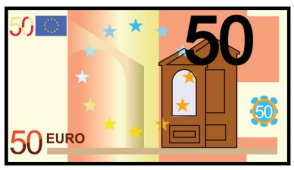 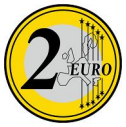
..... tiene .....€	..... tiene .....€	..... tiene. .....€