1.- Rodea los minutos que han pasado, en cada caso.

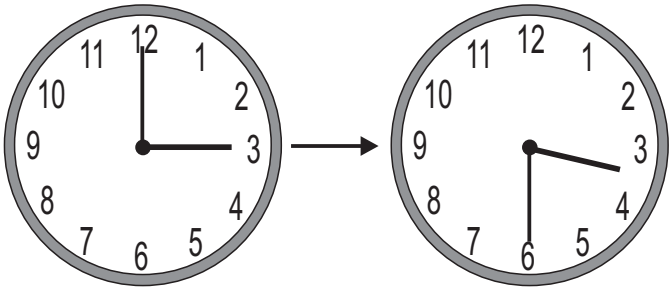

15 minutos 30 minutos 45 minutos 60 minutos

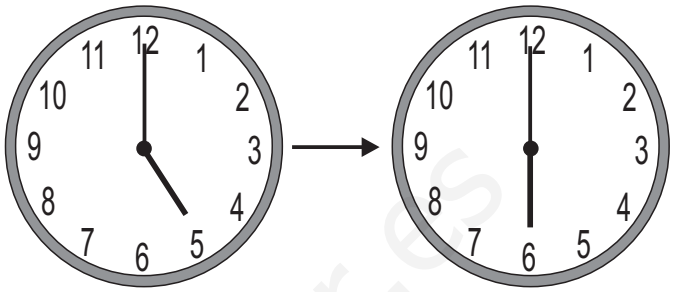

15 minutos 30 minutos 45 minutos 60 minutos

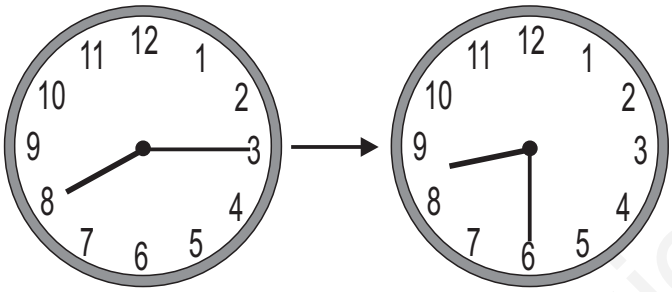

15 minutos 30 minutos 45 minutos 60 minutos

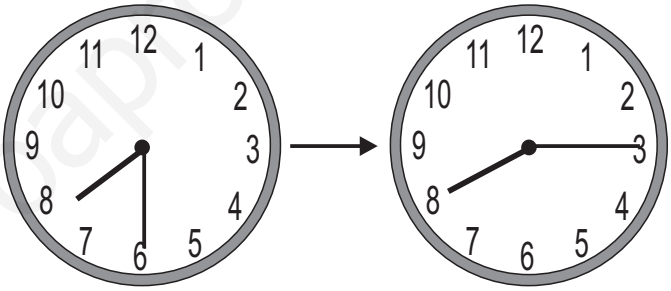

15 minutos 30 minutos 45 minutos 60 minutos

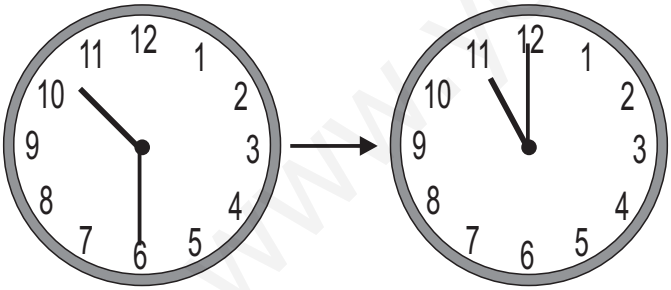

15 minutos 30 minutos 45 minutos 60 minutos

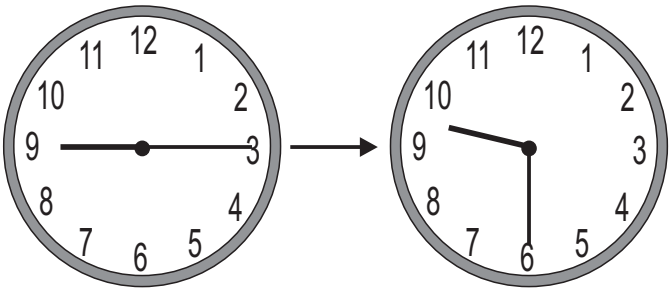

15 minutos 30 minutos 45 minutos 60 minutos

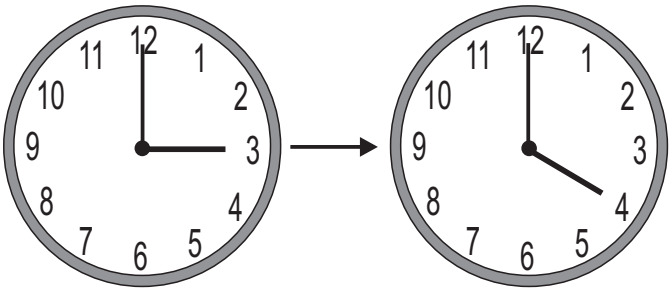

15 minutos 30 minutos 45 minutos 60 minutos

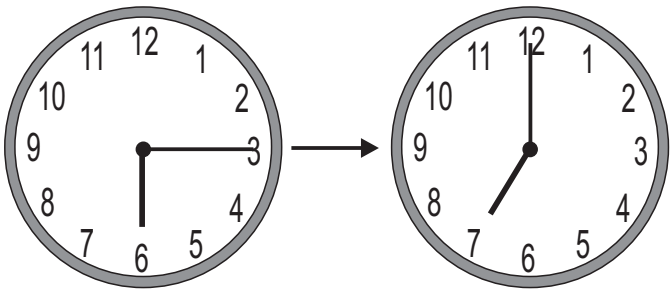

15 minutos 30 minutos 45 minutos 60 minutos

www.yoquieroaprobar.es

1.- Coloca las horas que se indican en los relojes

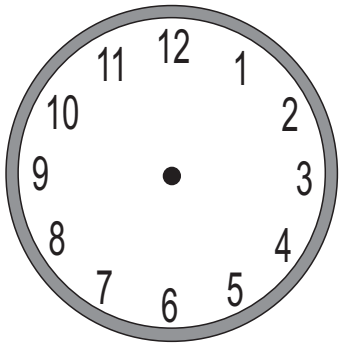

las 5 en punto

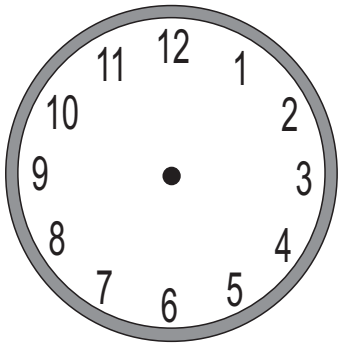

las 2 y media

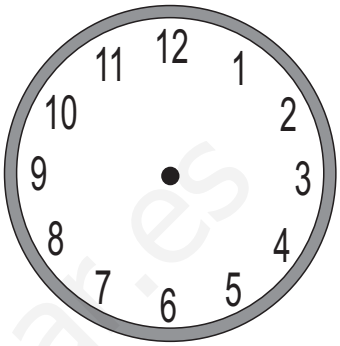

las 7 y cuarto

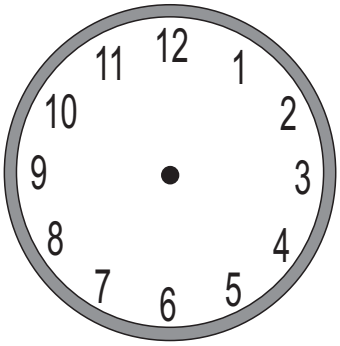

las 9 y media

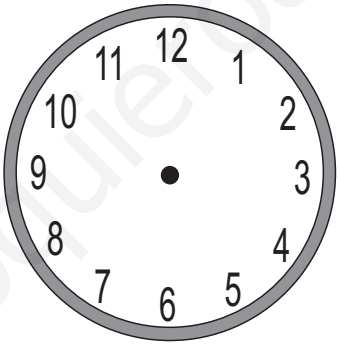

las 8 y cuarto

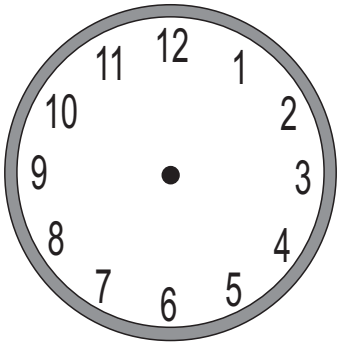

las 10 en punto

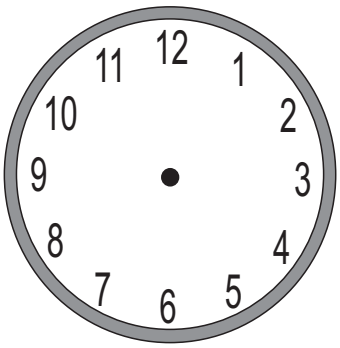

las 10 y cuarto

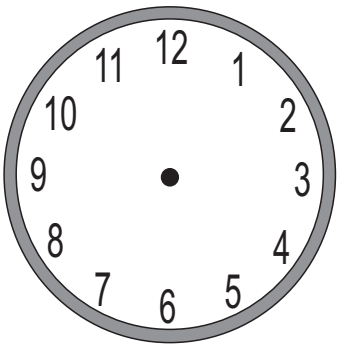

las 6 en punto

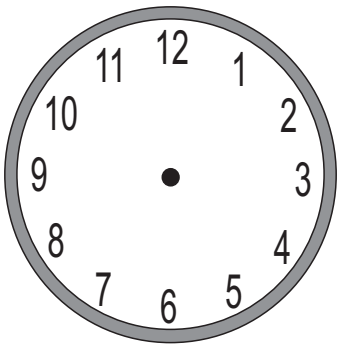

las 8 y media

www.yoquieroaprobar.es