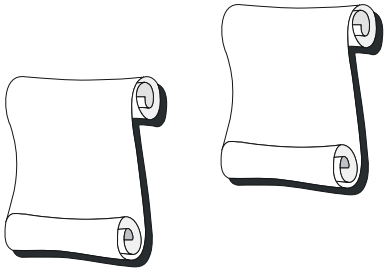

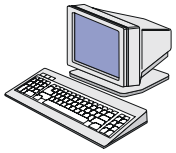

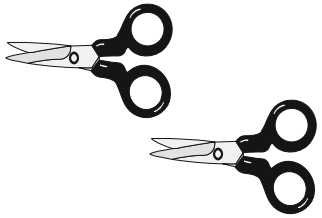

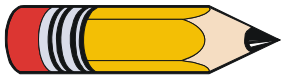

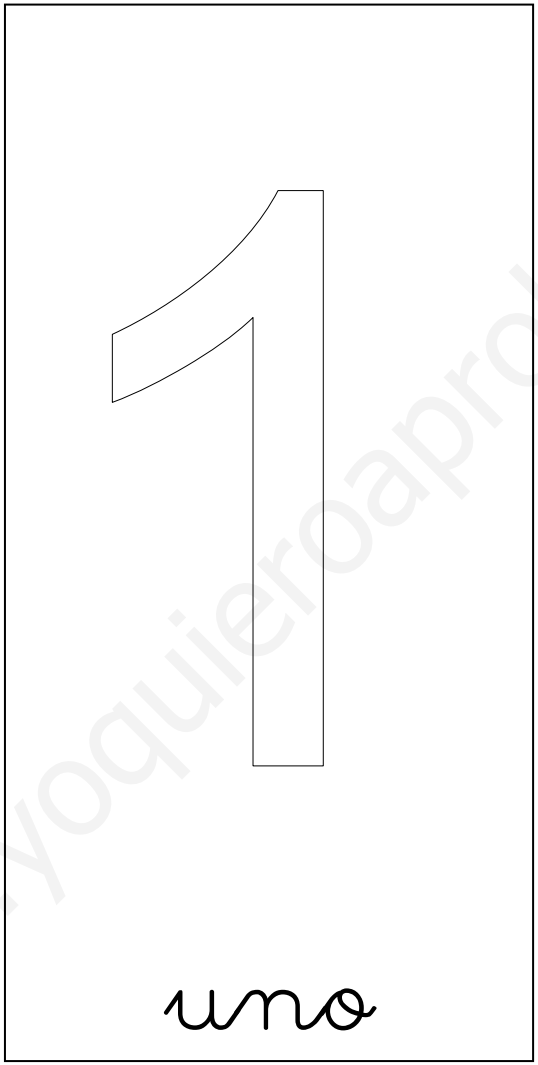

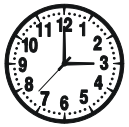

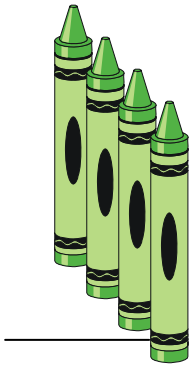

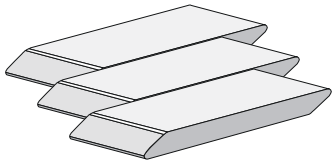

www.yoquieroaprobar.es

- Rodea los elementos que te indica el número. Escríbelo

Nombre: ..... Fecha: .....

Mª Carmen Tabarés L.A. Rojo

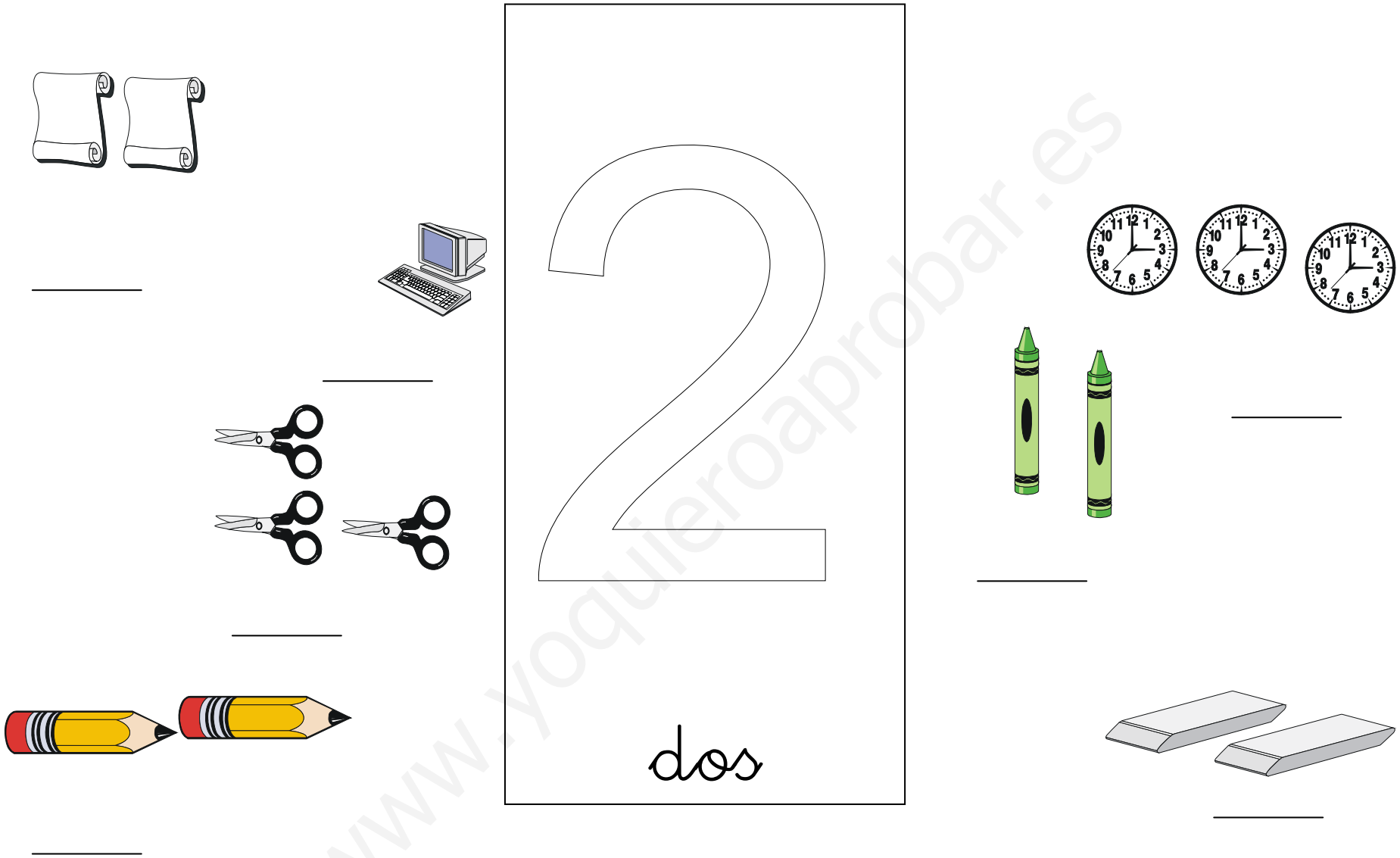

www.yoquieroaprobar.es

- Rodea los elementos que te indica el número. Escríbelo.

Nombre: ..... Fecha: .....

Mª Carmen Tabarés L.A. Rojo

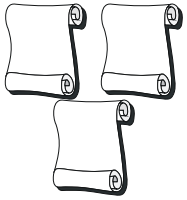

_____

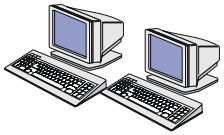

_____

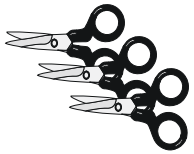

_____

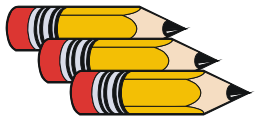

_____

3

tres

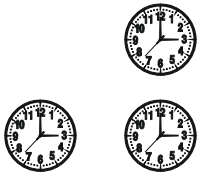

_____

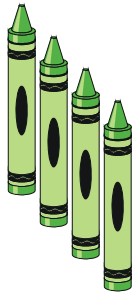

_____

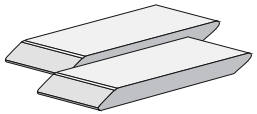

_____

www.yoquieroaprobar.es

- Rodea los elementos que te indica el número. Escríbelos.

Nombre: ..... Fecha: .....

Mª Carmen Tabarés L.A. Rojo

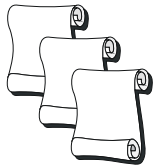

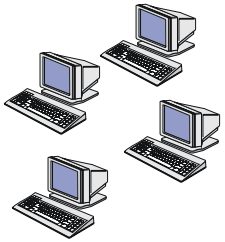

4

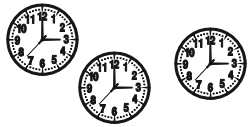

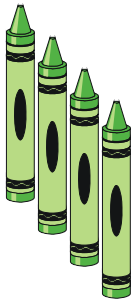

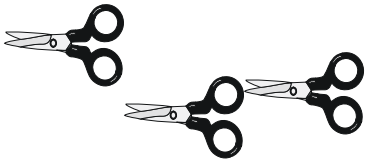

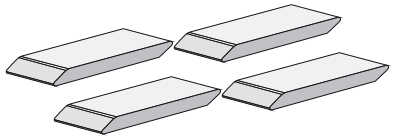

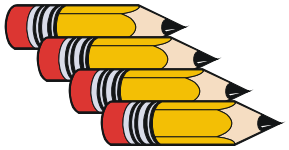

cuatro

www.yoquieroaprobar.es

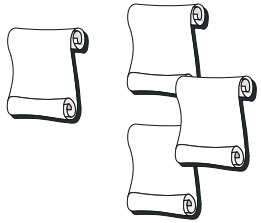

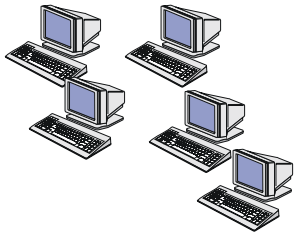

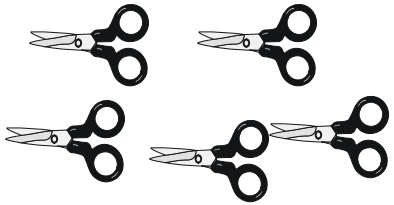

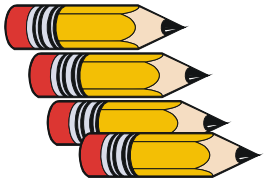

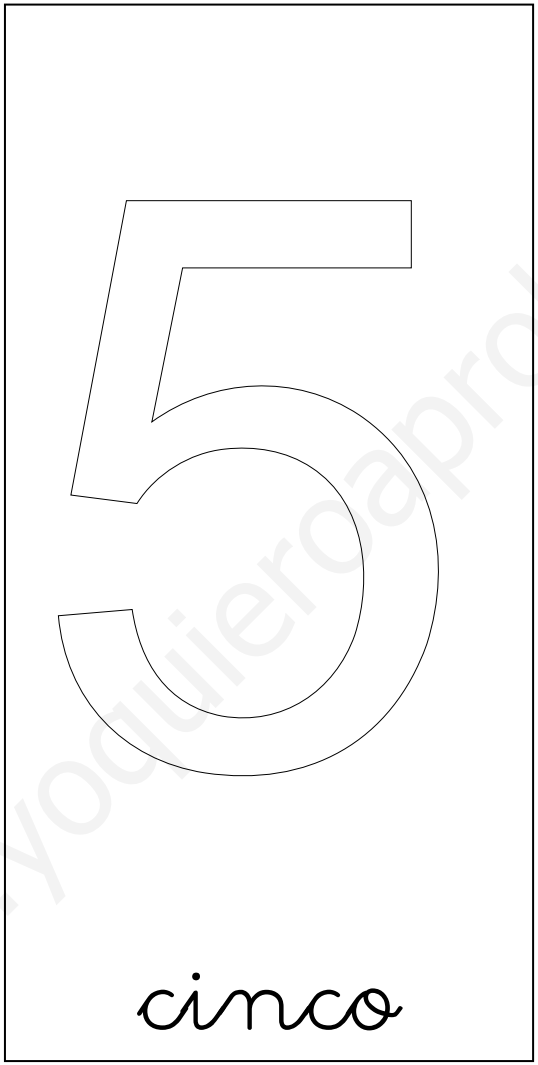

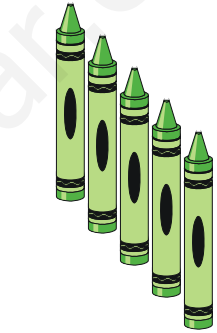

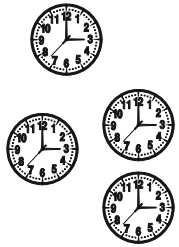

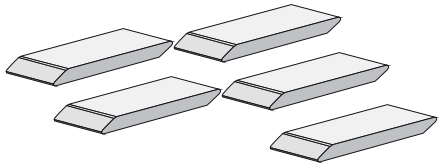

- Rodea los elementos que te indica el número. Escríbelo.

Nombre: ..... Fecha: .....

Mª Carmen Tabarés L.A. Rojo

www.yoquieroaprobar.es

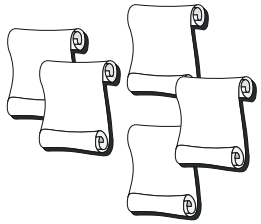

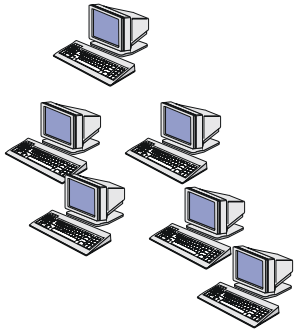

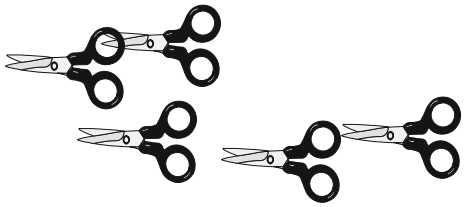

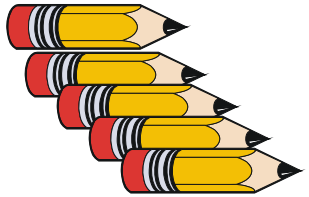

- Rodea los elementos que te indica el número. Escríbelo.

Nombre: ..... Fecha: .....

Mª Carmen Tabarés L.A. Rojo

6

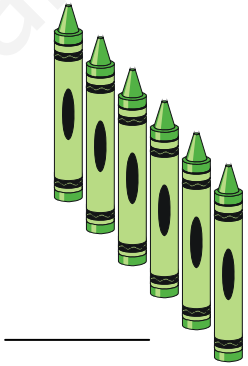

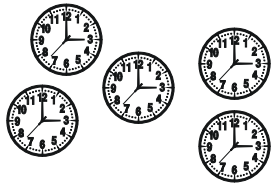

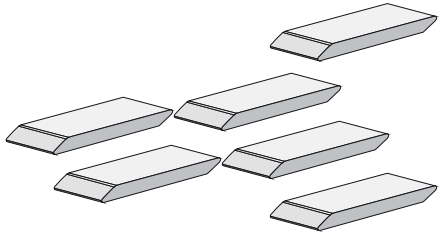

seis

www.yoquieroaprobar.es

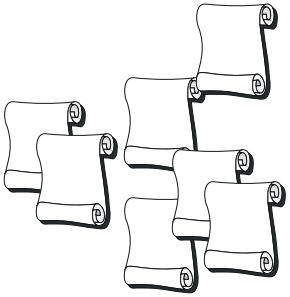

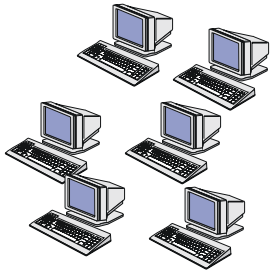

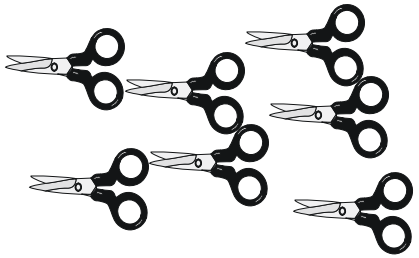

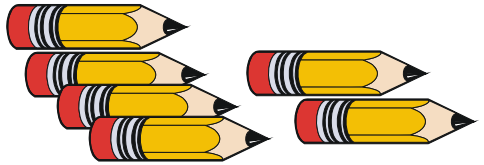

- Rodea los elementos que te indica el número. Escríbelo.

Nombre: ..... Fecha: .....

Mª Carmen Tabarés L.A. Rojo

7

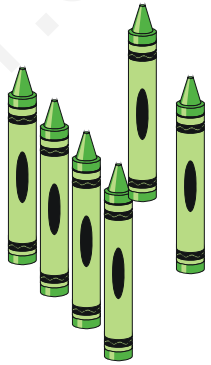

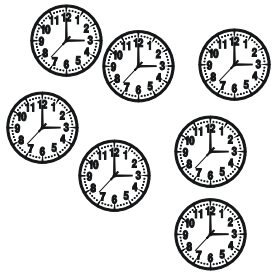

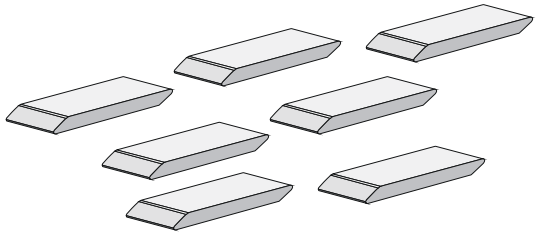

siete

www.yoquieroaprobar.es

- Rodea los elementos que te indica el número. Escríbelo.

Nombre: ..... Fecha: .....

Mª Carmen Tabarés L.A. Rojo

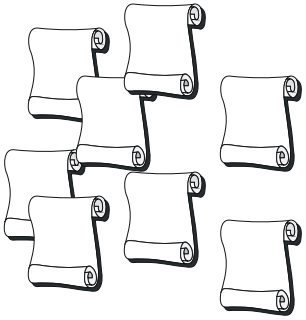

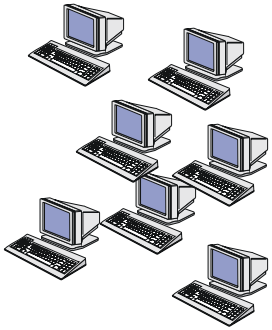

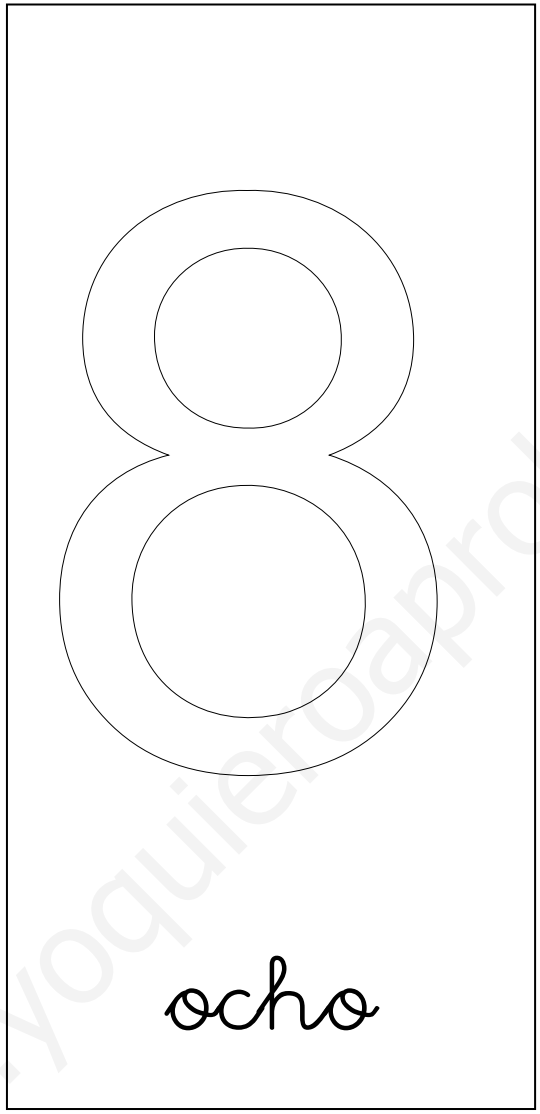

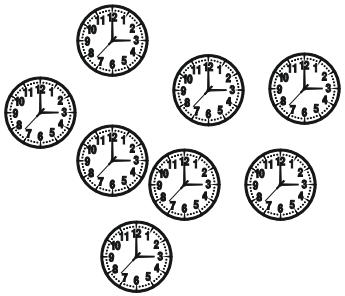

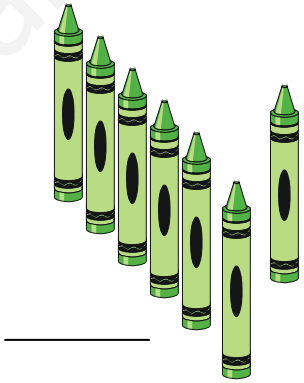

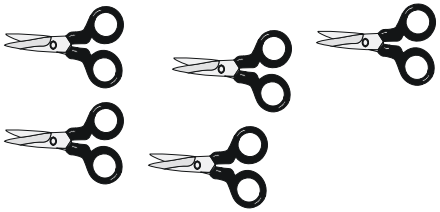

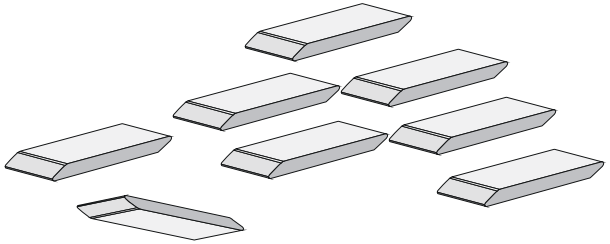

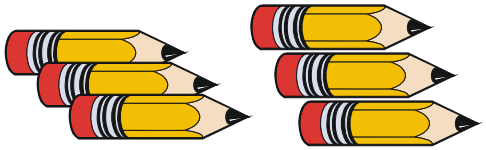

www.yoquieroaprobar.es

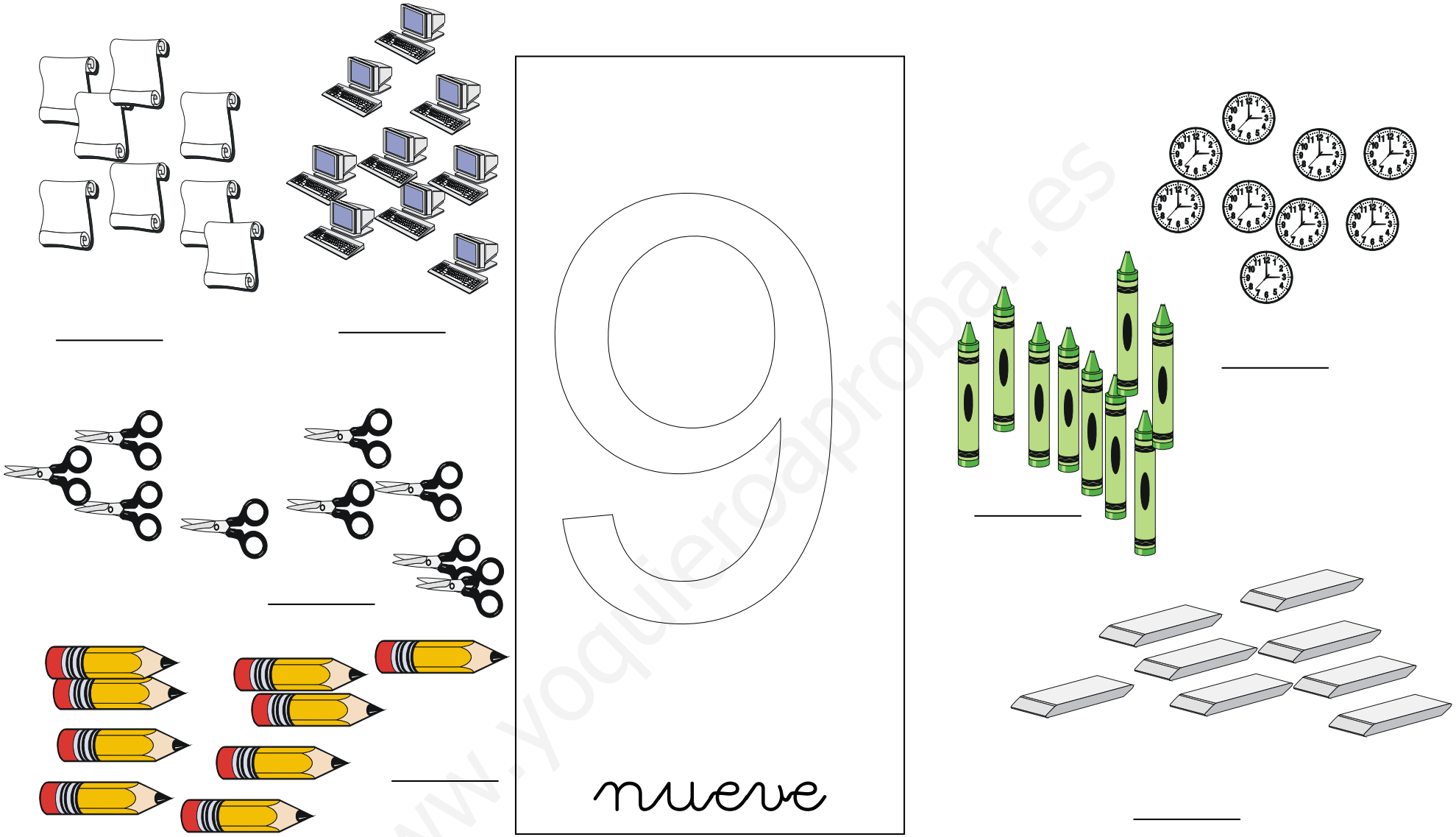

- Rodea los elementos que te indica el número. Escríbelo.

Nombre: ..... Fecha: .....

Mª Carmen Tabarés L.A. Rojo

www.yoquieroaprobar.es

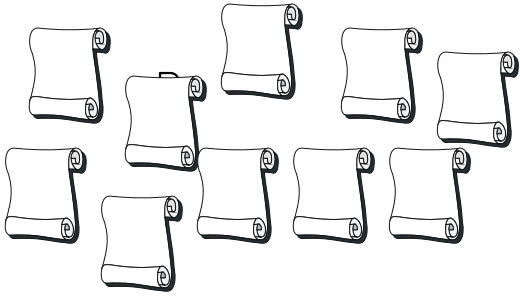

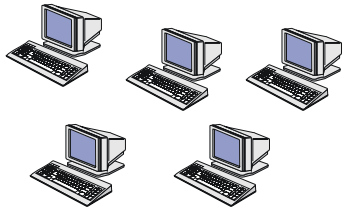

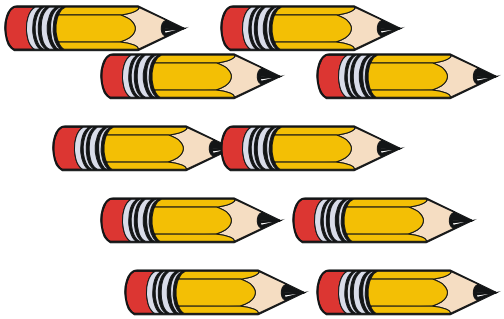

- Rodea los elementos que te indica el número. Escríbelo.

Nombre: ..... Fecha: .....

Mª Carmen Tabarés L.A. Rojo

10

diez

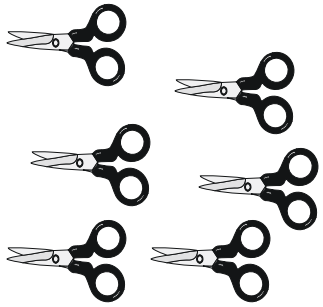

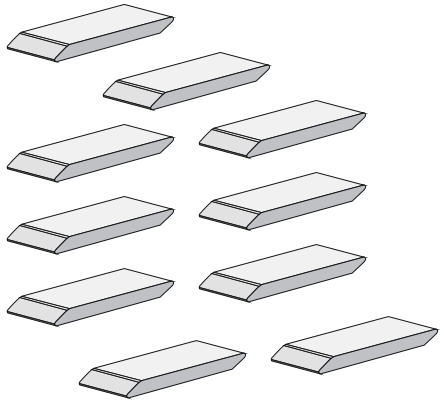

- Rodea los elementos que te indica el número. Escríbelo.

Nombre: ..... Fecha: .....

www.yoquieroaprobar.es

Mª Carmen Tabarés L.A. Rojo

③ Muchos

③ Pocos

www.yoquieroaprobar.es

Nombre: ..... Fecha: .....

③

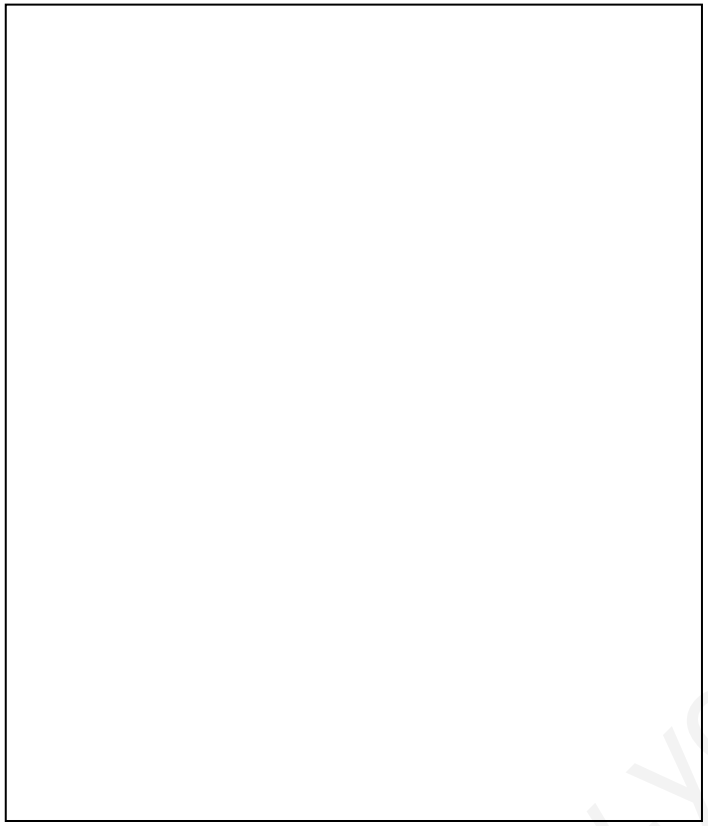

Pocos grande

③

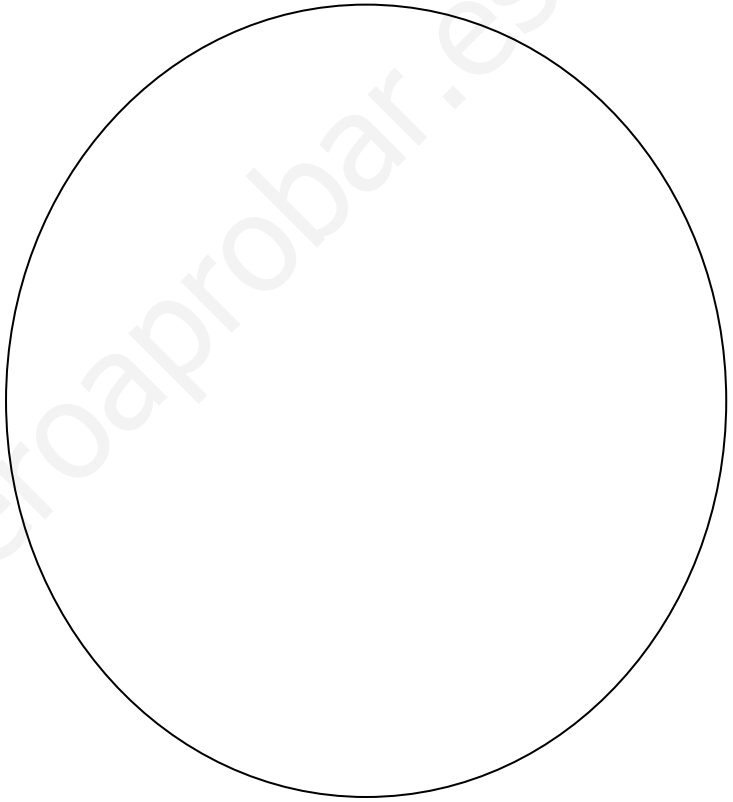

Muchos pequeños

Nombre: ..... Fecha: .....

www.yoquieroaprobar.es

- Rodea del mismo color los números que sean iguales.

10 14 12 18 10 12 14 10 17

11 15 17 19 16 12 11 10 14

10 12 17 19 18 12 13 17 13

11 15 14 10 19 18 17 12 13

Nombre: ..... Fecha: .....

www.yoquieroaprobar.es

- Encierra de rojo los números pares y de verde los impares.

0 1 4 5 6 9 12 8 2

8 3 1 2 10 11 13 15

20 28 22 27 21 20 24 23

1 20 11 4 13 15 27 29 14 16 4

Nombre: ..... Fecha: .....

www.yoquieroaprobar.es

Mª Carmen Tabarés L.A. Rojo

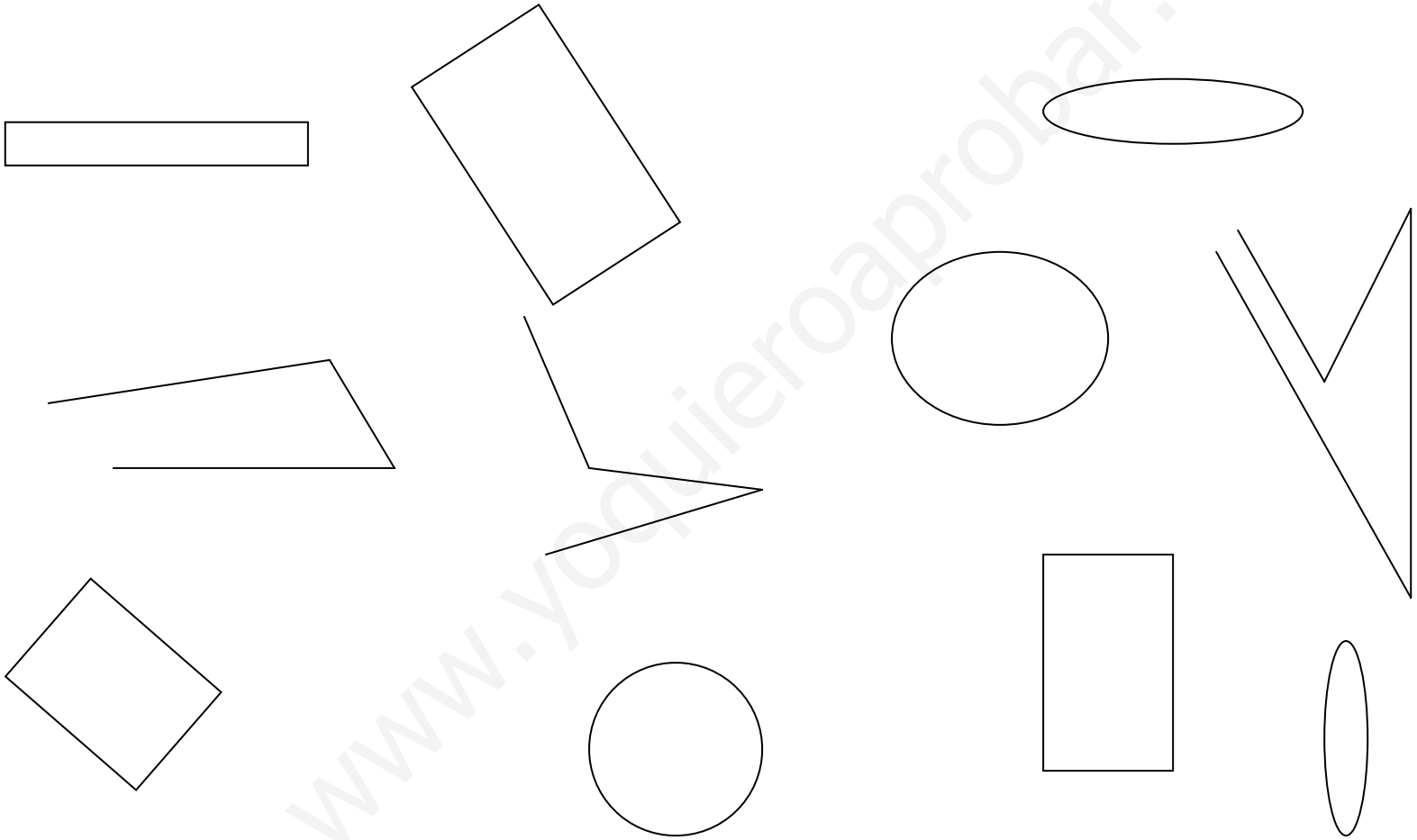

- Abierto y cerrado. Colorea del mismo color las líneas que sean iguales..

Nombre: ..... Fecha: .....

www.yoquieroaprobar.es

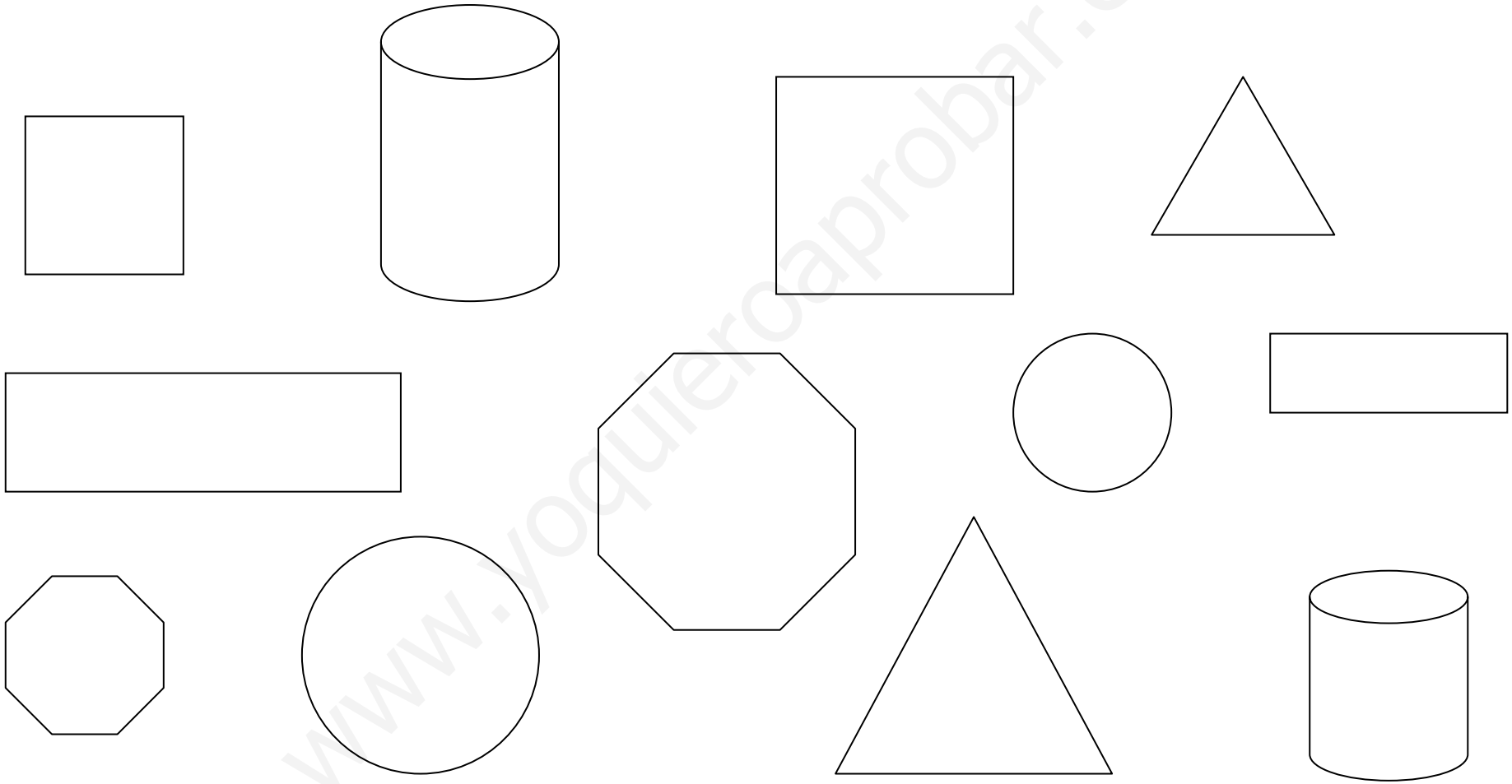

- Grande y pequeño. Colorea del mismo color las figuras de igual tamaño.

Nombre: ..... Fecha: .....

www.yoquieroaprobar.es

Mª Carmen Tabarés L.A. Rojo

- Rodea del mismo color los números que son iguales:

0 1 2 3 4 5

1 3 5 0 2 4 1 2 4 0

2 1 5 4 1 3 0 1 5

0 1 2 3 4 5 5 4 3 2

5 1 0 4 3 0 2 1 5

Nombre: ..... Fecha: .....

www.yoquieroaprobar.es

Mª Carmen Tabarés L.A. Rojo

- Rodea del mismo color los números que son iguales:

0 1 2 3 4 5 6 7 8 9

1 9 0 2 8 3 7 5 0 4

2 4 0 6 8 0 1 0 3

5 7 2 1 3 0 9 7 8 5

0 3 4 9 7 3 6 1 5

Nombre: ..... Fecha: .....

www.yoquieroaprobar.es

Mª Carmen Tabarés L.A. Rojo

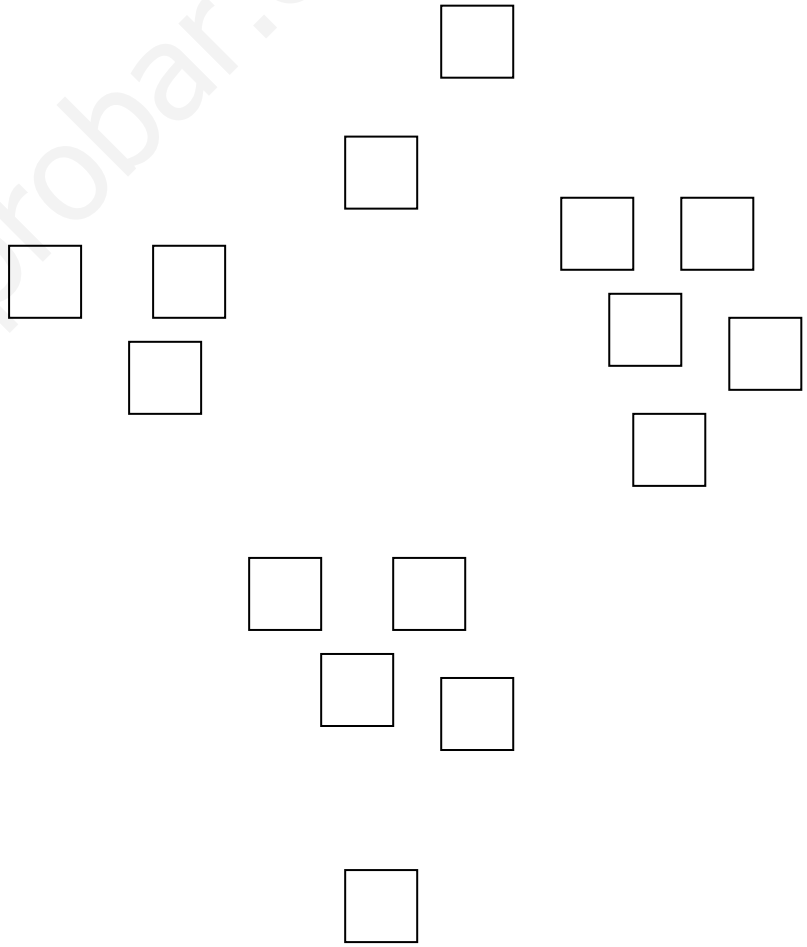

- Relaciona cada número con su cantidad:

1

2

3

4

5

Nombre: ..... Fecha: .....

www.yoquieroaprobar.es

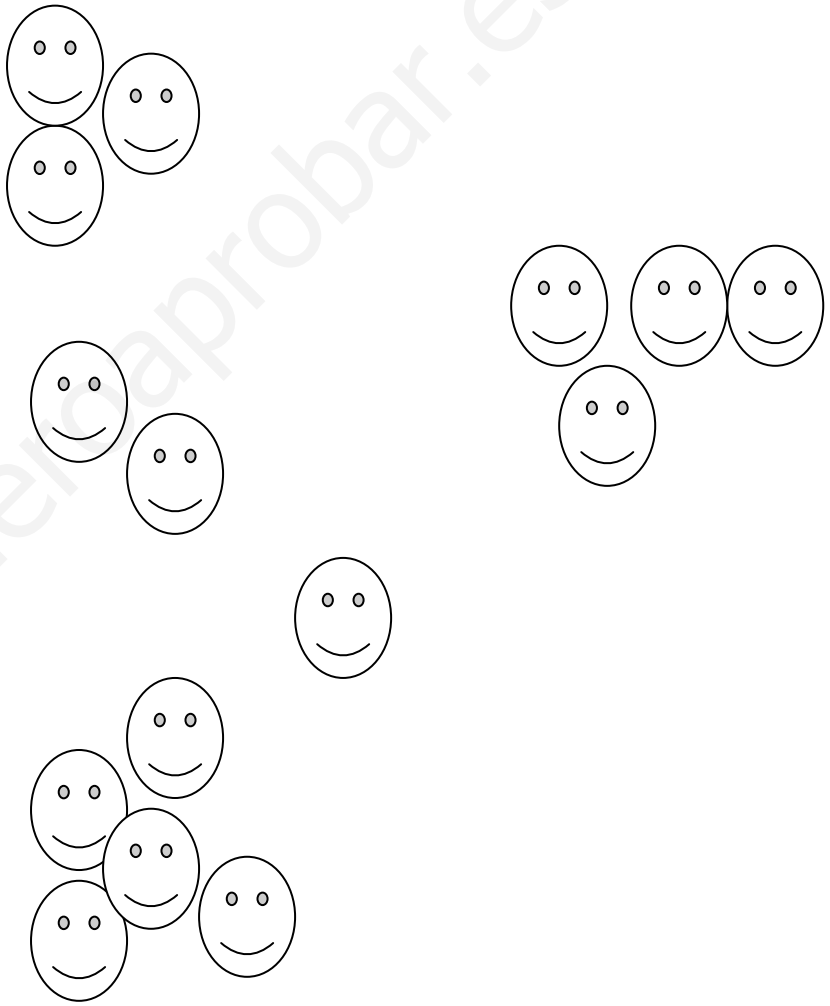

- Relaciona cada número con su cantidad.

1

2

3

4

5

Nombre: ..... Fecha: .....

www.yoquieroaprobar.es

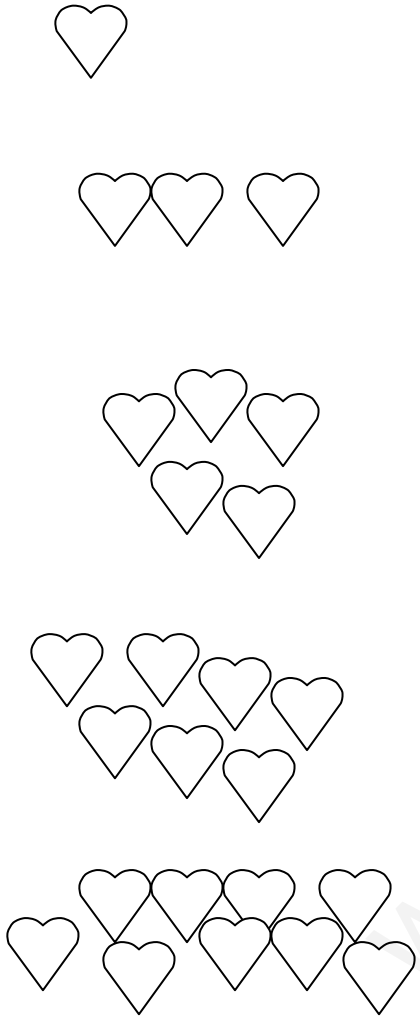

- Relaciona cada número con su cantidad:

1
2
3
4
5
6
7
8
9

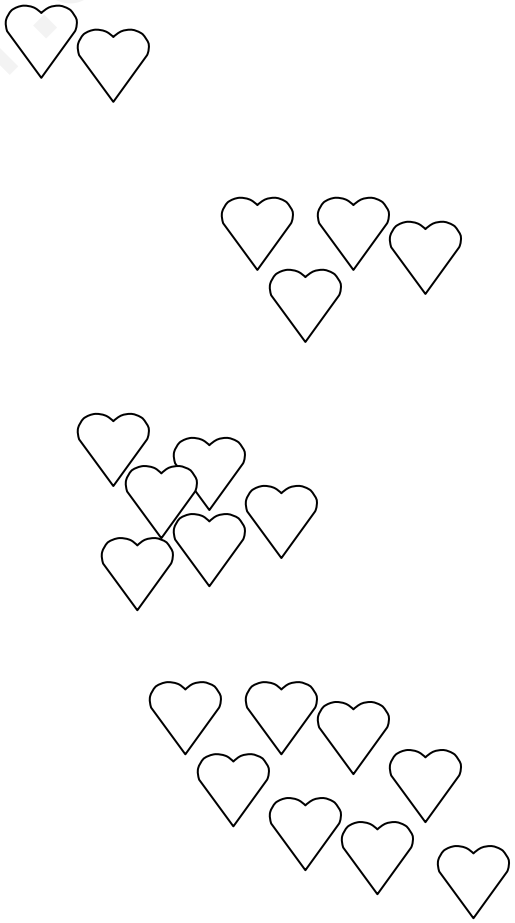

Nombre: ..... Fecha: .....

www.yoquieroaprobar.es

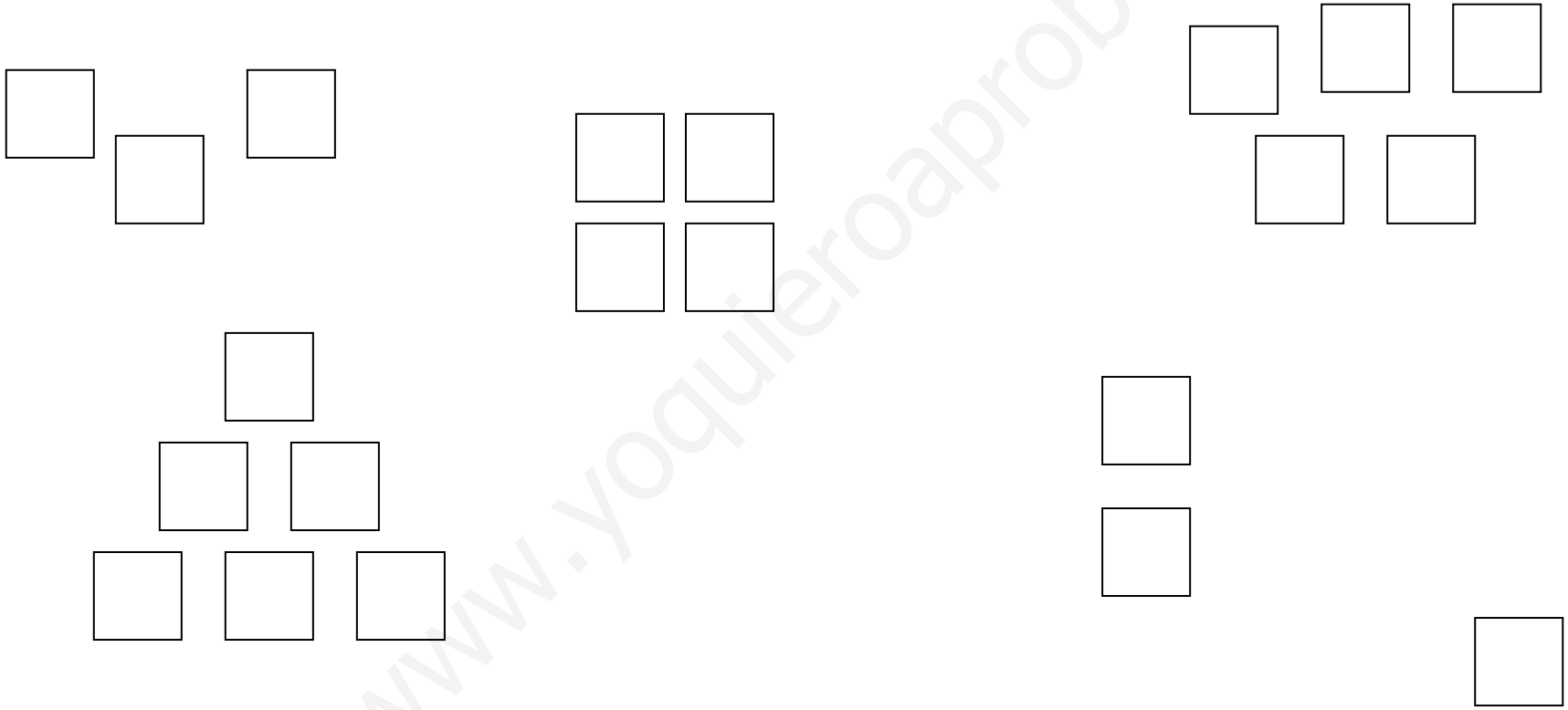

- Relaciona cada número con su cantidad:

1 2 3 4 5 6

Nombre: ..... Fecha: .....

www.yoquieroaprobar.es

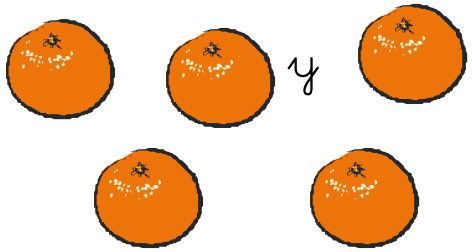

- Cuenta y completa.-

y son .....

..... y ..... son .....

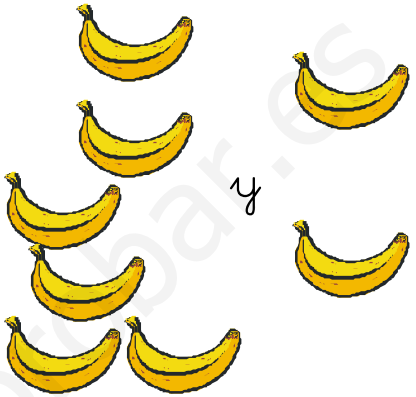

y son.....

..... y ..... son.....

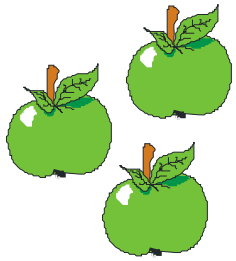

y

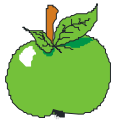

son .....

..... y ..... son .....

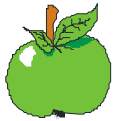

y

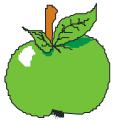

son.....

..... y ..... son.....

Nombre: ..... Fecha: .....

www.yoquieroaprobar.es

Mª Carmen Tabarés L.A. Rojo

- Cuenta y completa.-

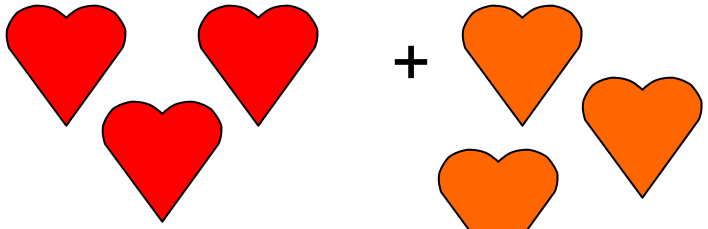

+

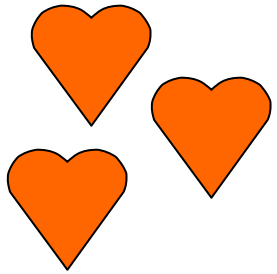

- .....

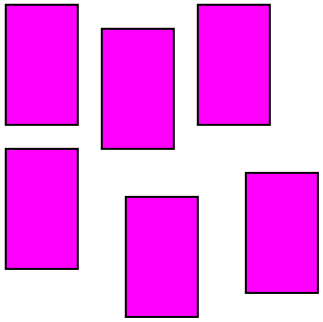

+

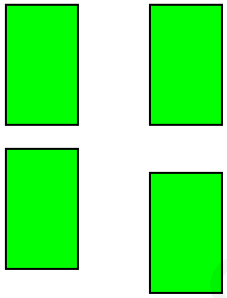

- .....

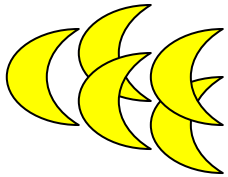

+

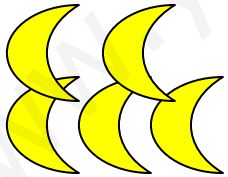

-.....

Nombre: ..... Fecha: .....

www.yoquieroaprobar.es

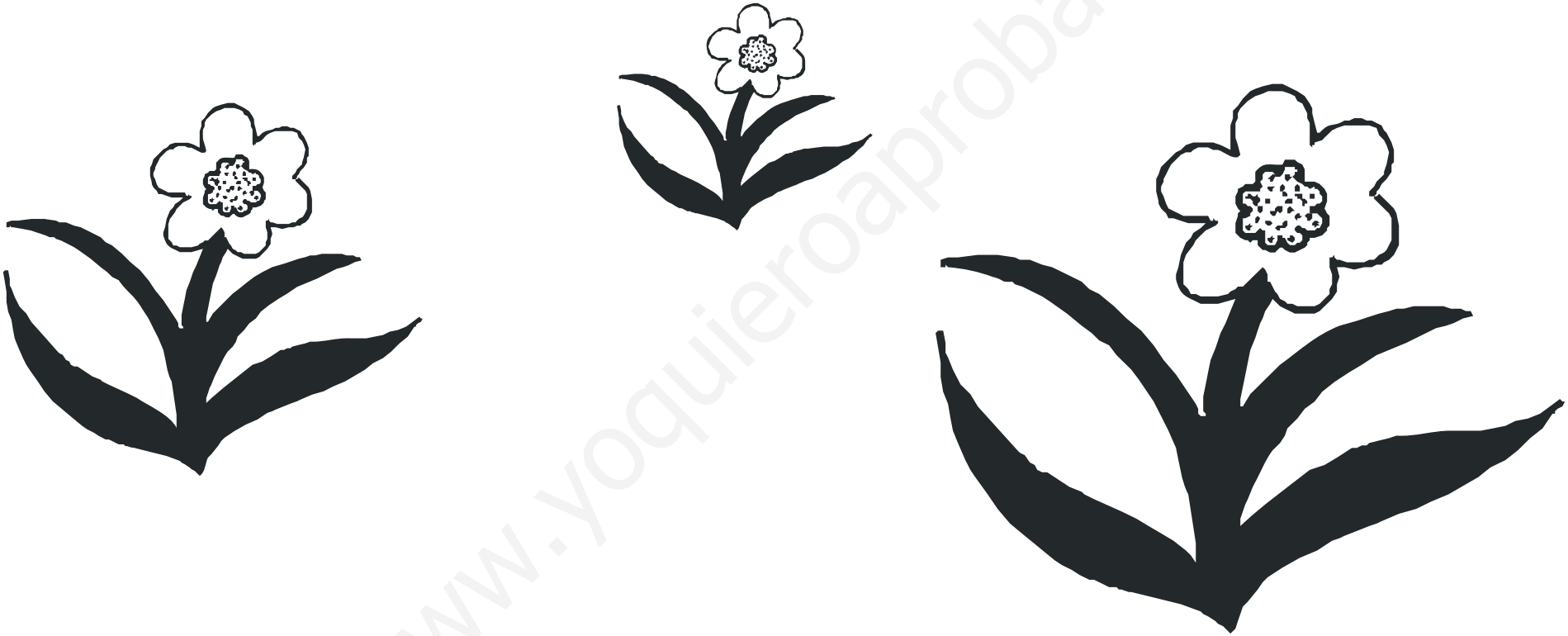

- Colorea con el color indicado: mediana, rojo; pequeña, naranja y grande , azul

www.yoquieroaprobar.es

Nombre: ..... Fecha: .....

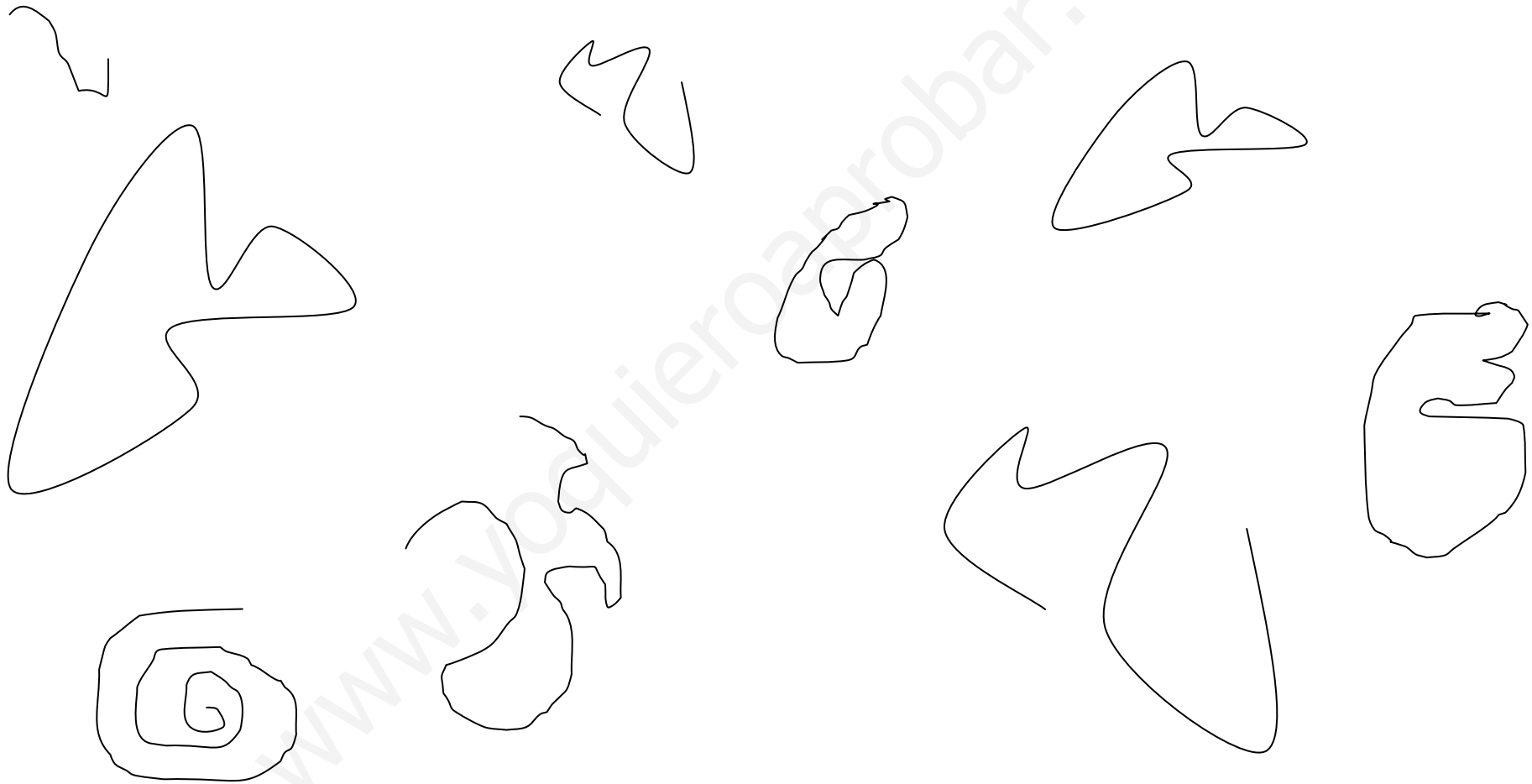

- Repasa en azul las líneas cerradas y en rojo las líneas abiertas.

www.yoquieroaprobar.es

Nombre: ..... Fecha: .....

Mª Carmen Tabarés L.A. Rojo

Derecha - izquierda

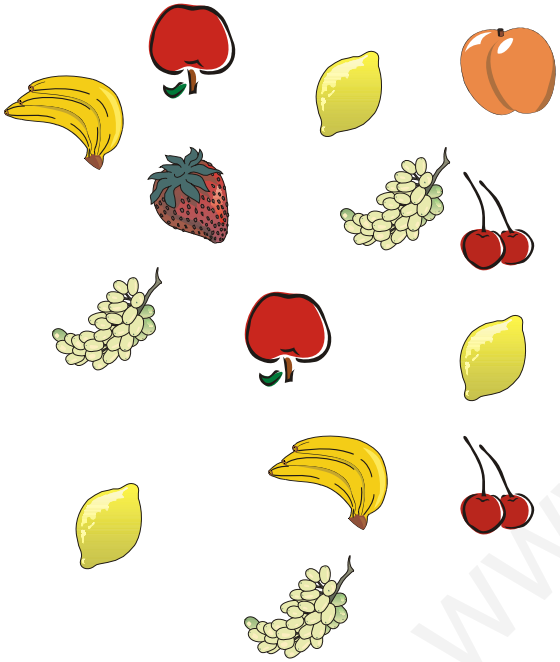

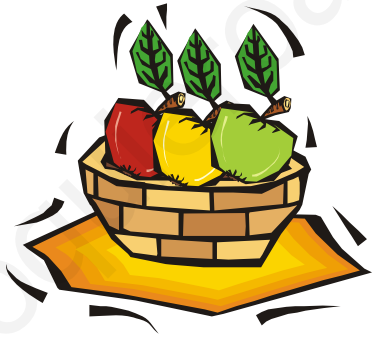

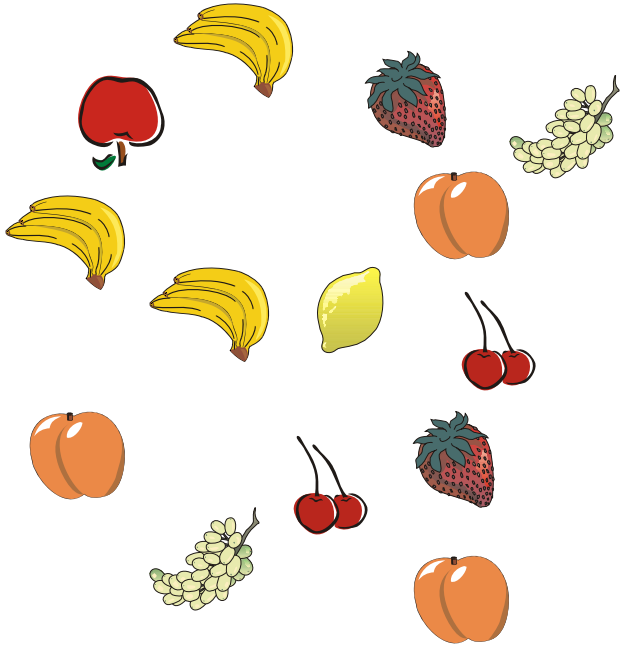

- Encierra con rojo los limones que están a la derecha del frutero.
- Tacha las uvas que están a la izquierda.
- Encierra con verde los plátanos que están a la derecha.
- Tacha los melocotones de la izquierda

Nombre: ..... Fecha: .....

Mª Carmen Tabarés L.A. Rojo

www.yoquieroaprobar.es